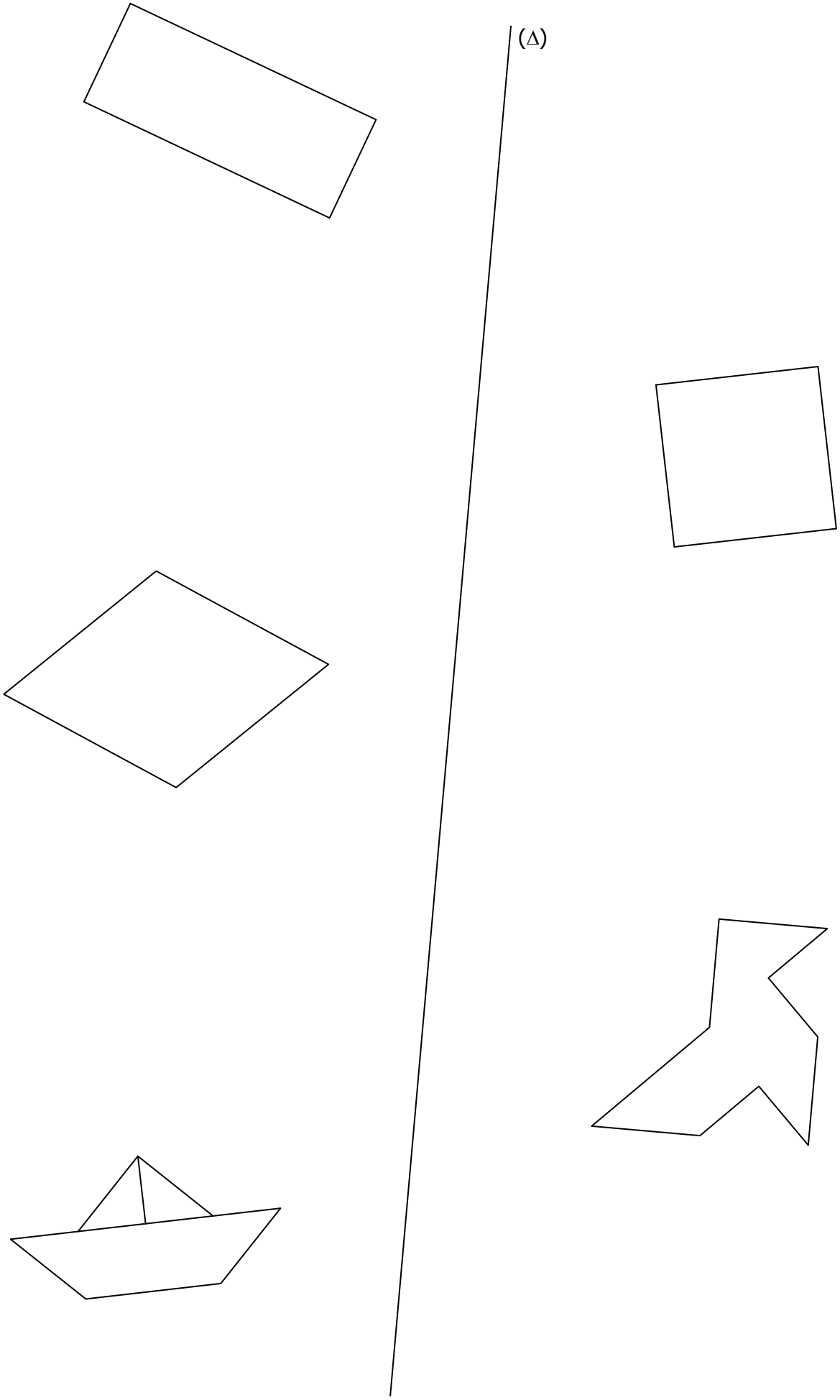

Construire les symétriques des figures suivantes par rapport à l'axe (Δ) :

CORRIGE – M. QUET

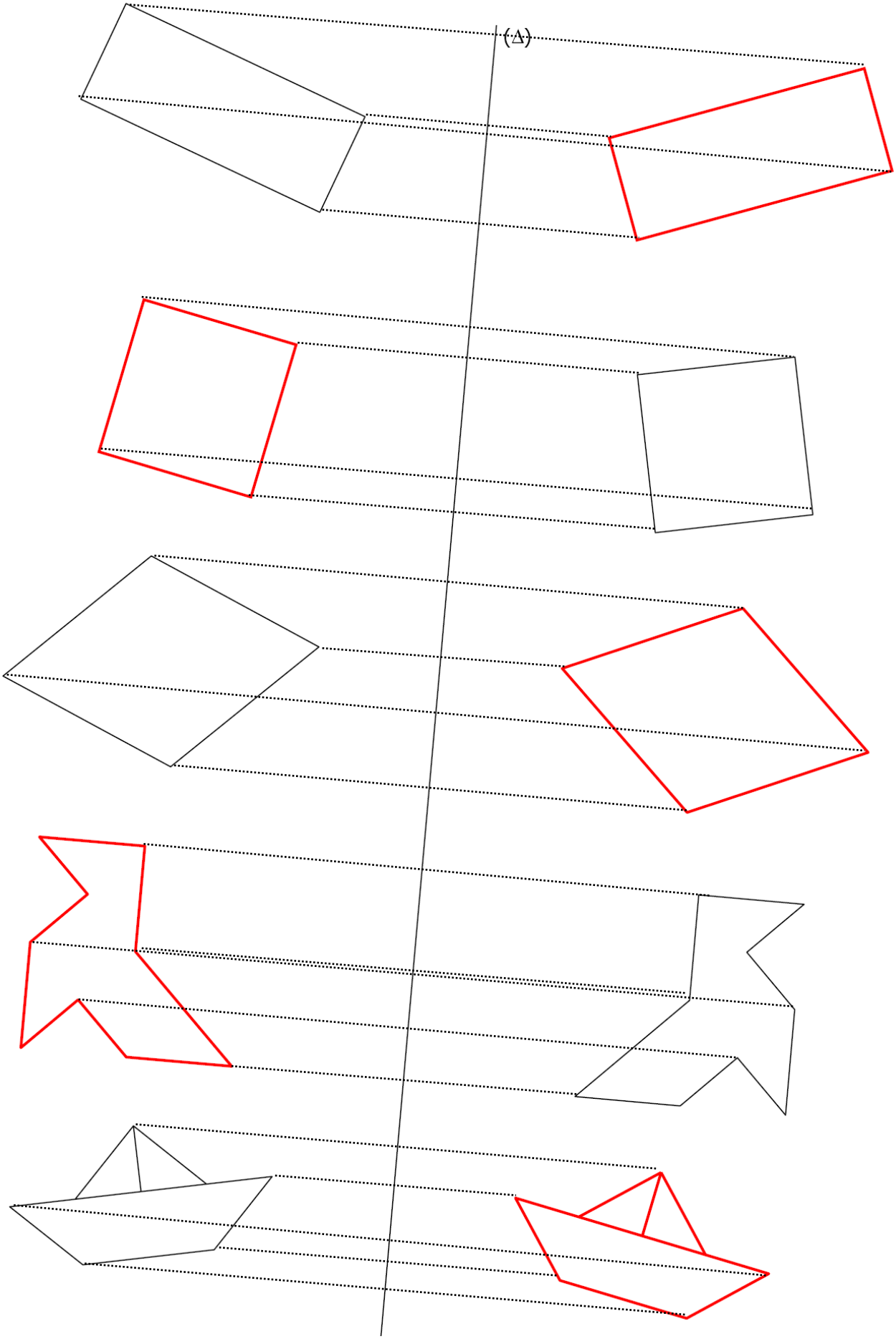

Construire les symétriques des figures suivantes par rapport à l'axe (Δ) :